Hint

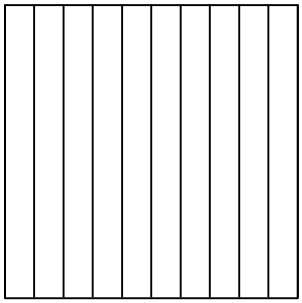

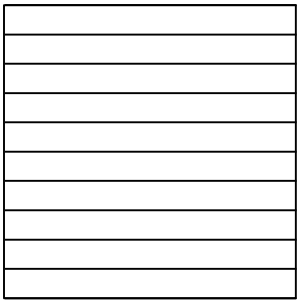

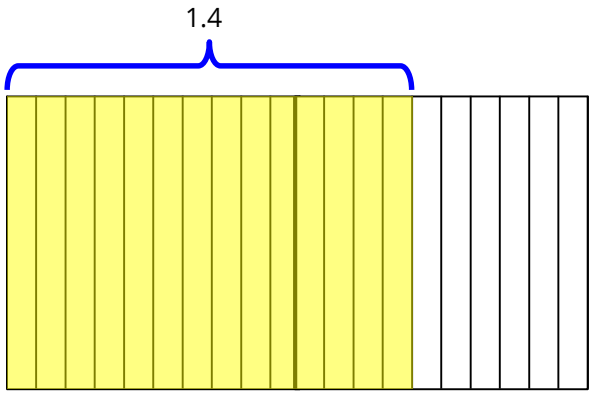

Consider using a large square sectioned into 10 equal parts to represent one whole. How could you use the squares to represent 1.4 and 2.2?

Use the square with the horizontal lines to build 2.2. It would be a good idea to use a different color for shading it.

Remember, you are building a model of 1.4 x 2.2.